Filling in NumberLines Name:

**Fill in the blanks on the number line. Each numberline increments by 1.**

**1)**

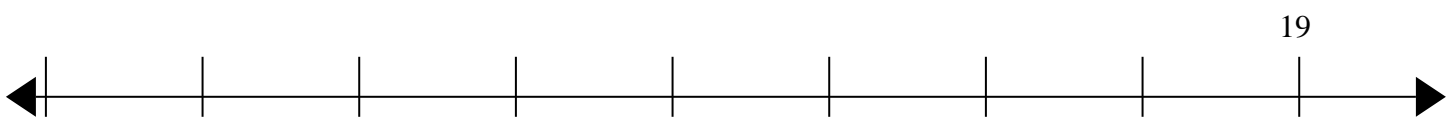


**2)**

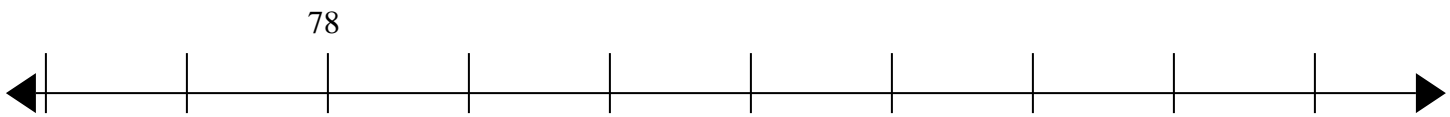


**3)**

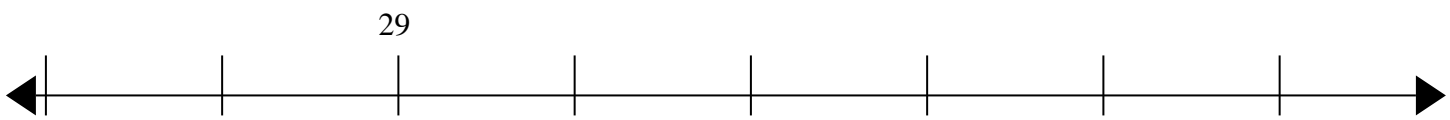


**4)**

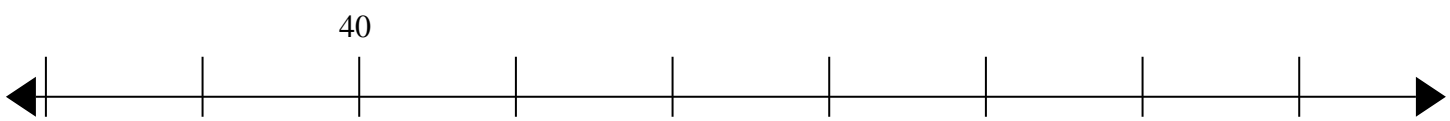


**5)**

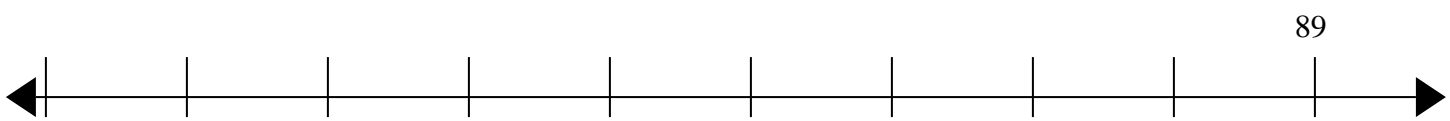


**6)**

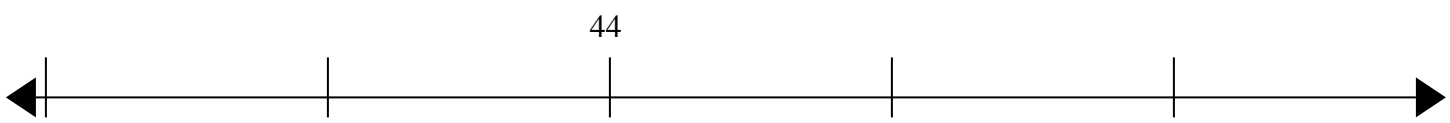


**7)**

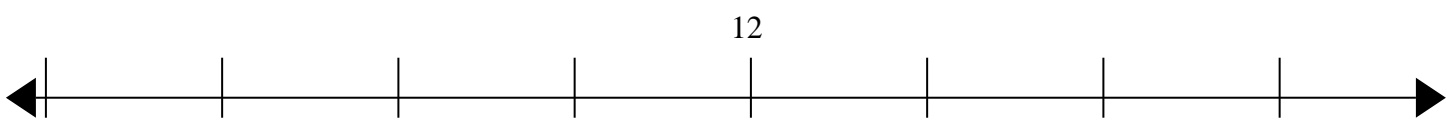


**8)**

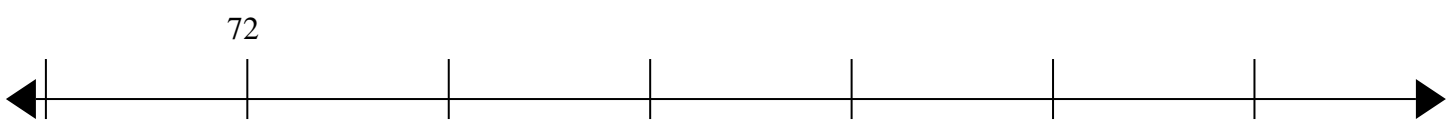


**9)**

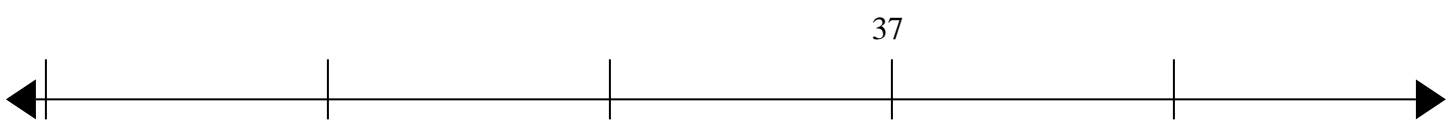


**10)**

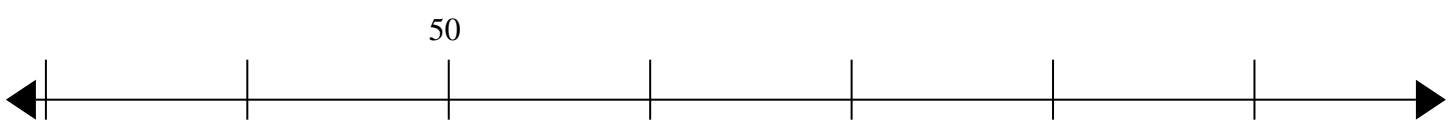

Filling in NumberLines Name: **Answer Key**

**Fill in the blanks on the number line. Each numberline increments by 1.**

**1)** 11 12 13 14 15 16 17 18 19

**2)** 76 77 78 79 80 81 82 83 84 85

**3)** 27 28 29 30 31 32 33 34

**4)** 38 39 40 41 42 43 44 45 46

**5)** 80 81 82 83 84 85 86 87 88 89

**6)** 42 43 44 45 46

**7)** 8 9 10 11 12 13 14 15

**8)** 71 72 73 74 75 76 77

**9)** 34 35 36 37 38

**10)** 48 49 50 51 52 53 54