Filling in NumberLines Name:

Fill in the blanks on the number line. Each numberline increments by 1.

1)

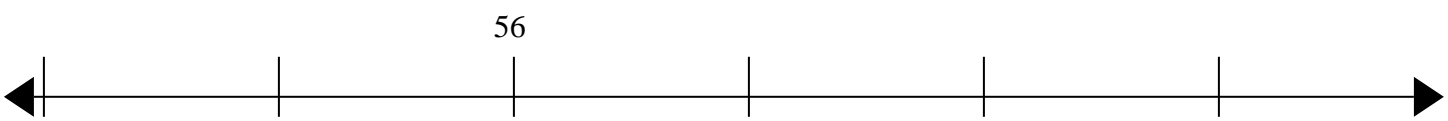

2)

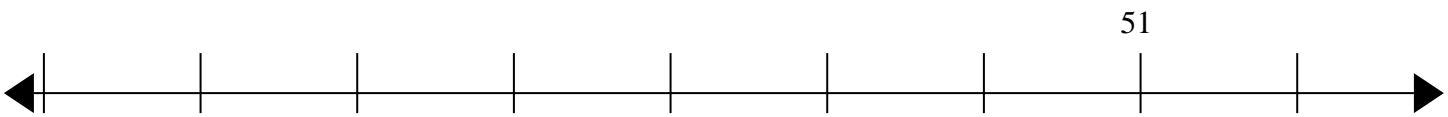

3)

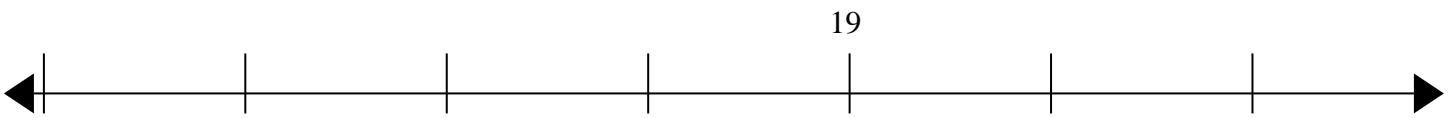

4)

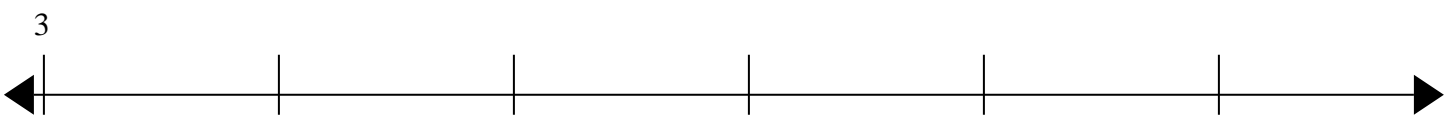

5)

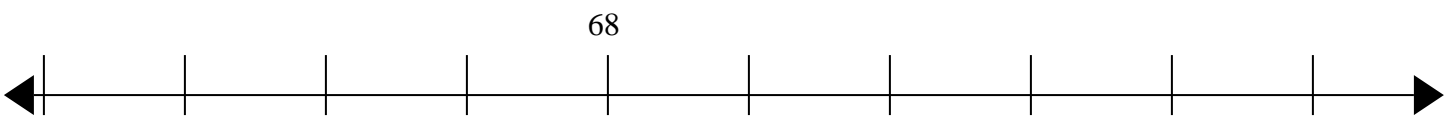

6)

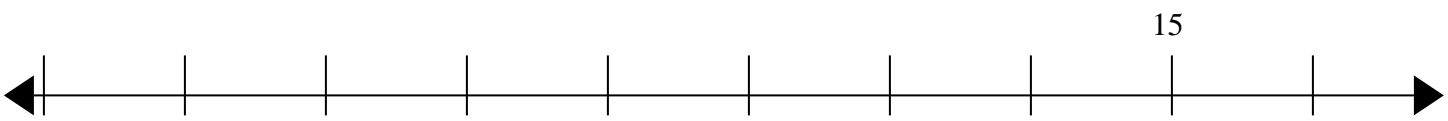

7)

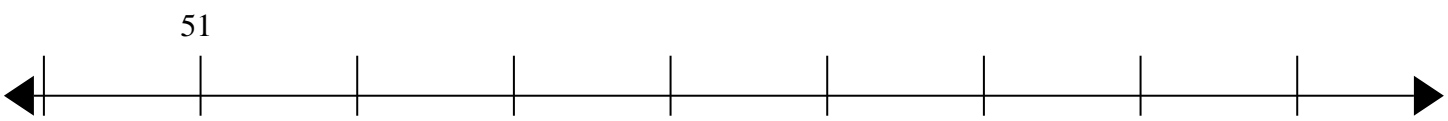

8)

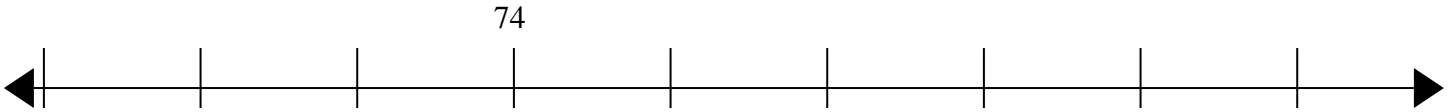

9)

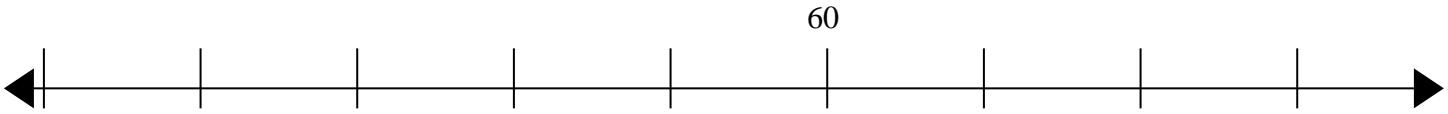

10)

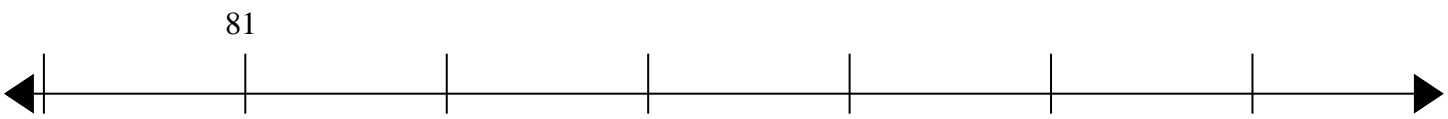

1-10	90	80	70	60	50	40	30	20	10	0

Filling in NumberLines Name: **Answer Key**

Fill in the blanks on the number line. Each numberline increments by 1.

1) 54 55 56 57 58 59

2) 44 45 46 47 48 49 50 51 52

3) 15 16 17 18 19 20 21

4) 3 4 5 6 7 8

5) 64 65 66 67 68 69 70 71 72 73

6) 7 8 9 10 11 12 13 14 15 16

7) 50 51 52 53 54 55 56 57 58

8) 71 72 73 74 75 76 77 78 79

9) 55 56 57 58 59 60 61 62 63

10) 80 81 82 83 84 85 86

1-10	90	80	70	60	50	40	30	20	10	0