Creating Clocks Name:

Draw the hour and minute hand on the clocks so they represent the time shown.

1) 3:15

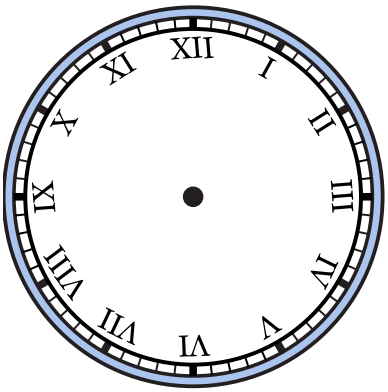

2) 1:45

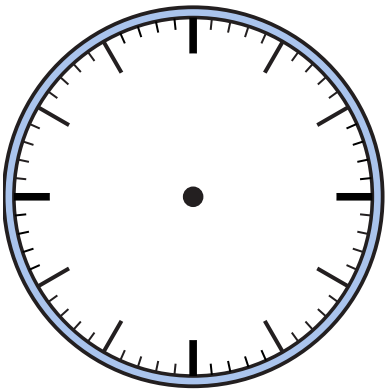

3) 8:35

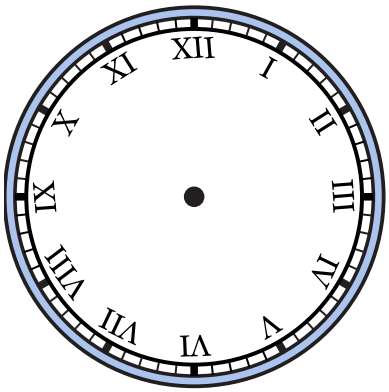

4) 2:45

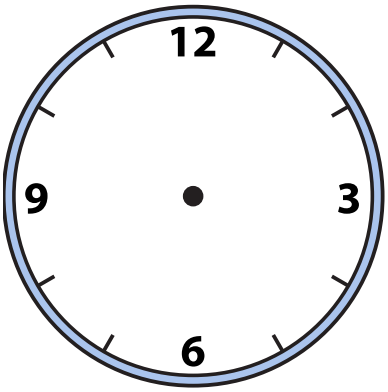

5) 2:35

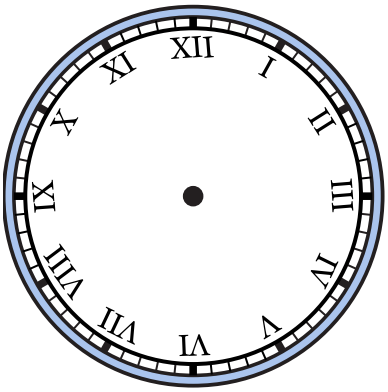

6) 4:55

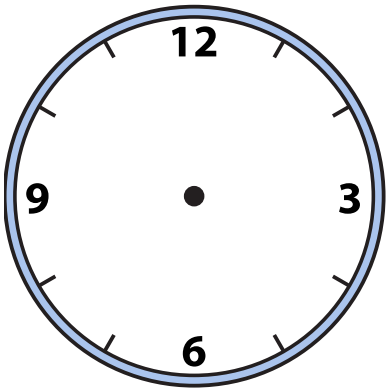

7) 7:25

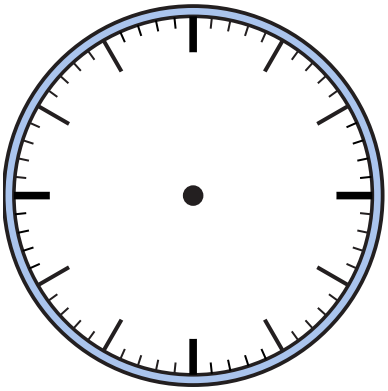

8) 4:05

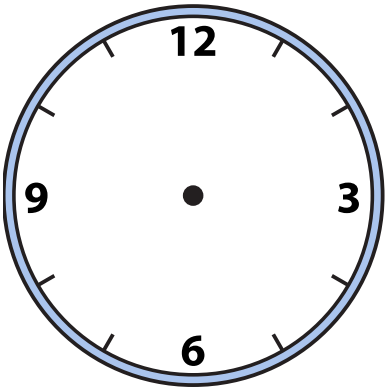

9)

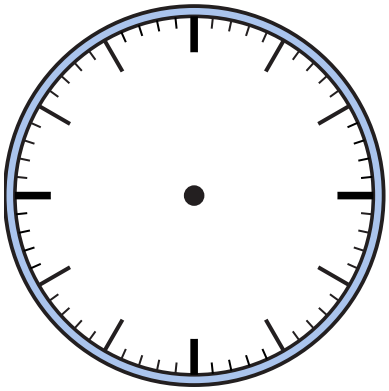

12:35

Creating Clocks Name: **Answer Key**

Draw the hour and minute hand on the clocks so they represent the time shown.

1) 3:15

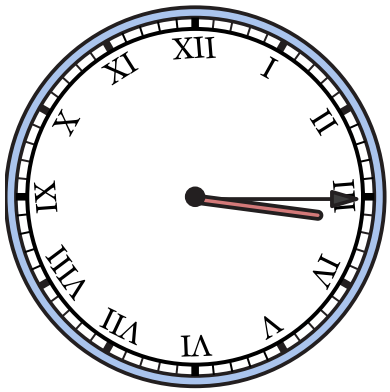

2) 1:45

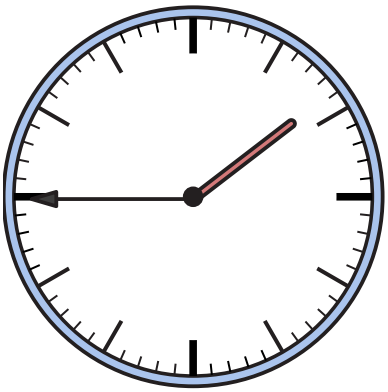

3) 8:35

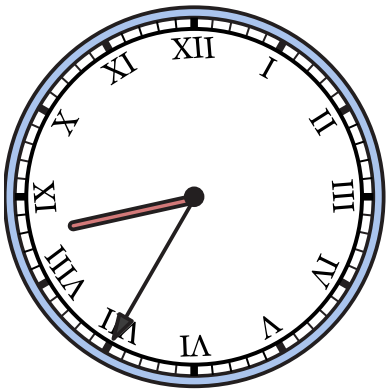

4) 2:45

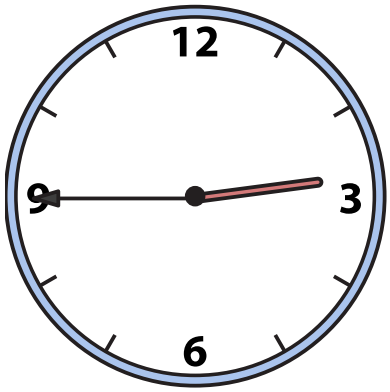

5) 2:35

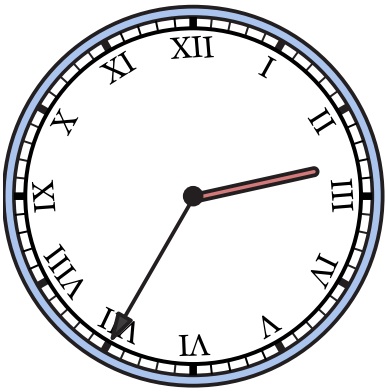

6) 4:55

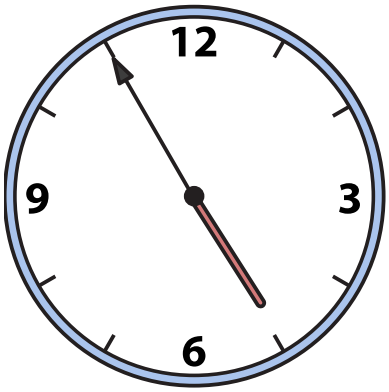

7) 7:25

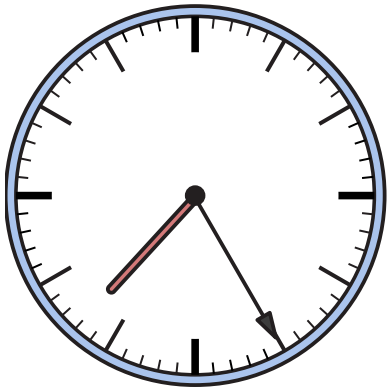

8) 4:05

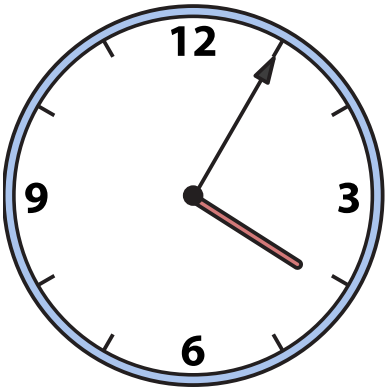

9)

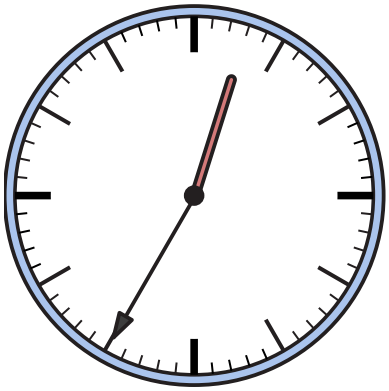

12:35