Creating Clocks Name:

Draw the hour and minute hand on the clocks so they represent the time shown.

1)

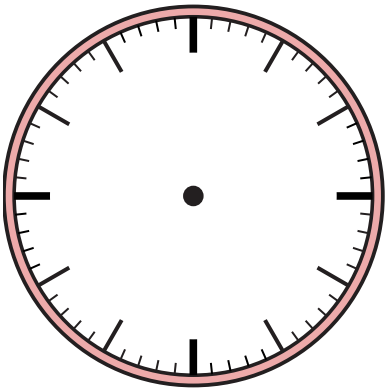

11:50

2) 8:45

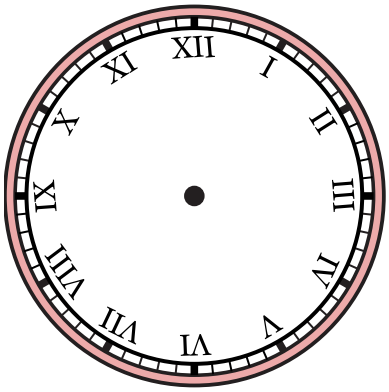

3) 1:22

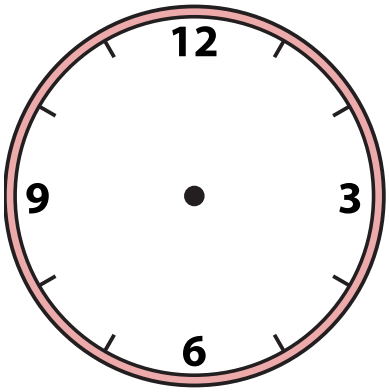

4)

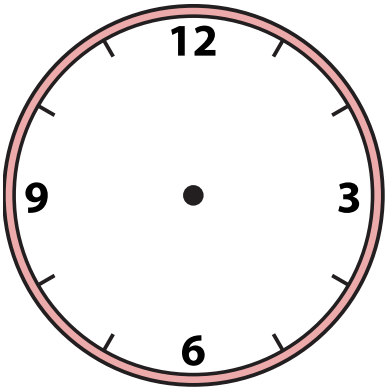

10:31

5)

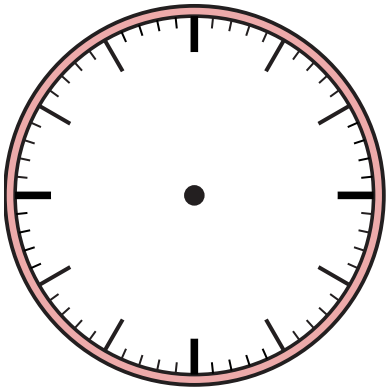

12:45

6)

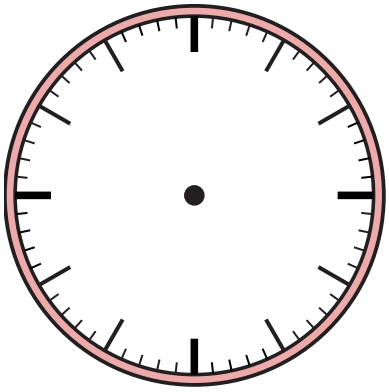

12:30

7) 3:32

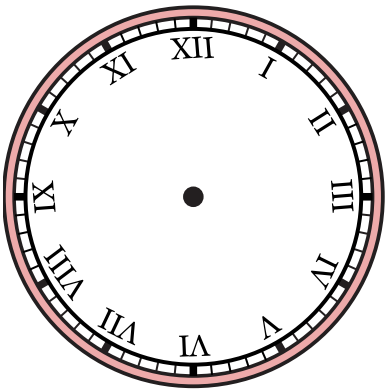

8) 4:00

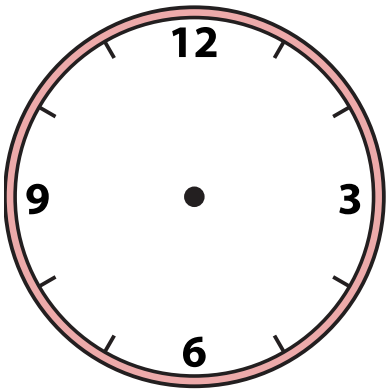

9) 5:33

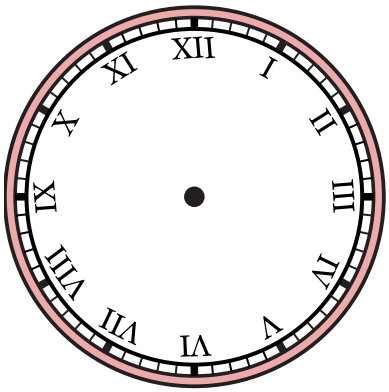

Creating Clocks Name: **Answer Key**

Draw the hour and minute hand on the clocks so they represent the time shown.

1)

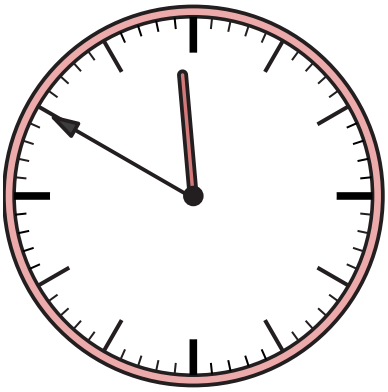

11:50

2) 8:45

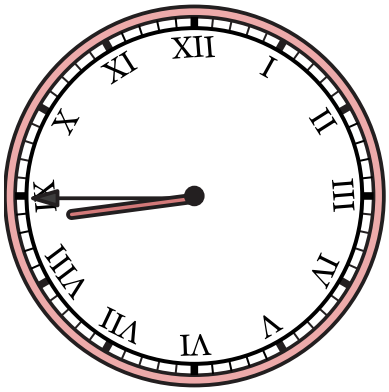

3) 1:22

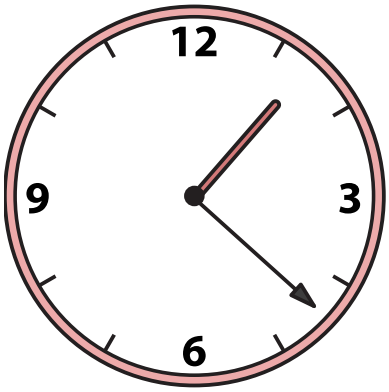

4)

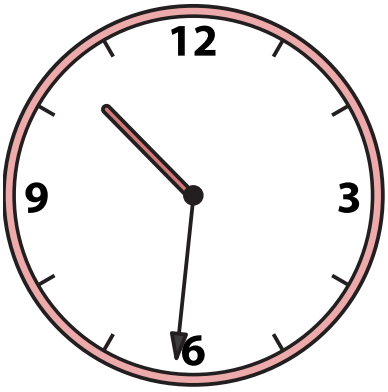

10:31

5)

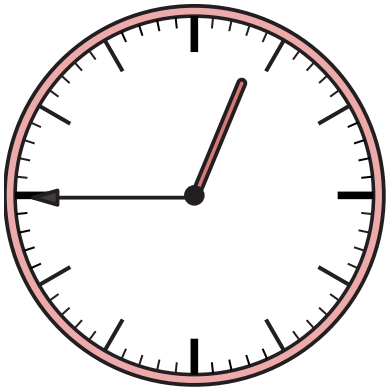

12:45

6)

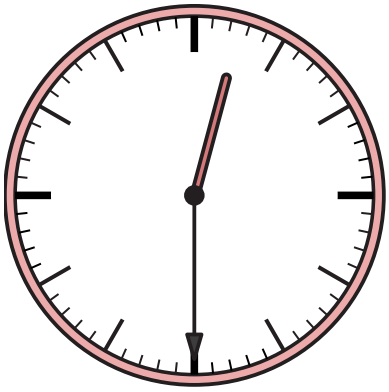

12:30

7) 3:32

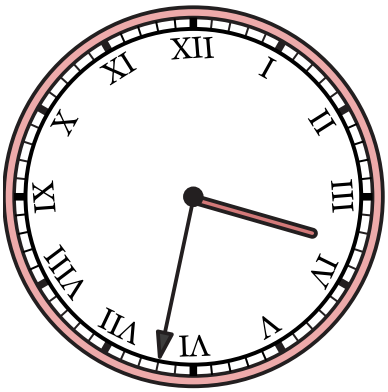

8) 4:00

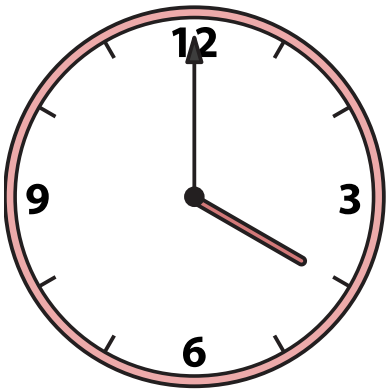

9) 5:33

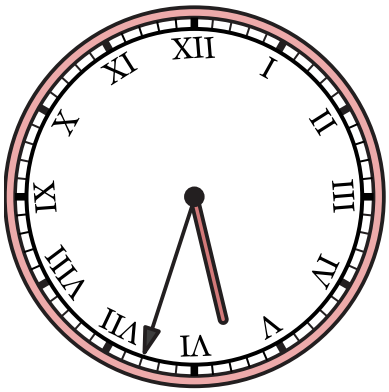