Creating Clocks Name:

Draw the hour and minute hand on the clocks so they represent the time shown.

1) 9:45

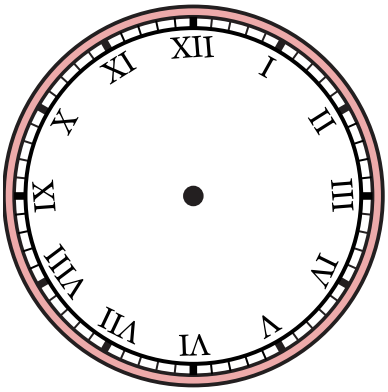

2) 5:55

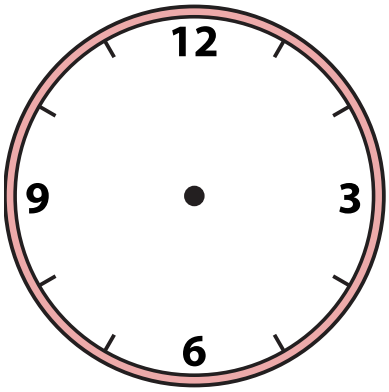

3) 9:06

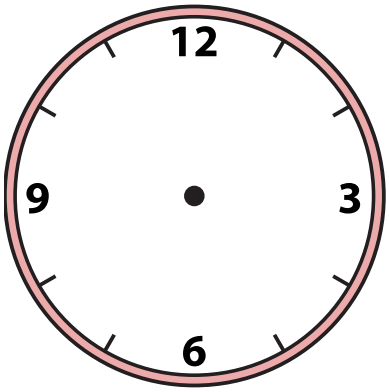

4)

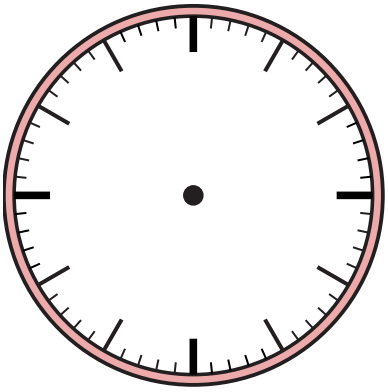

12:01

5) 7:17

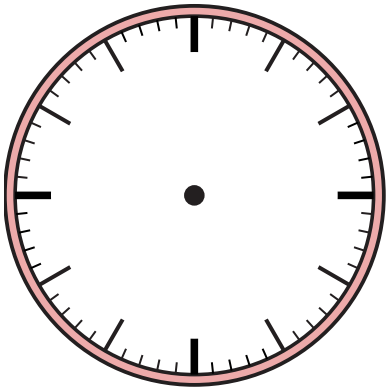

6) 2:10

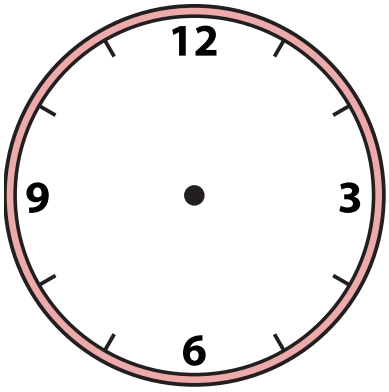

7) 7:02

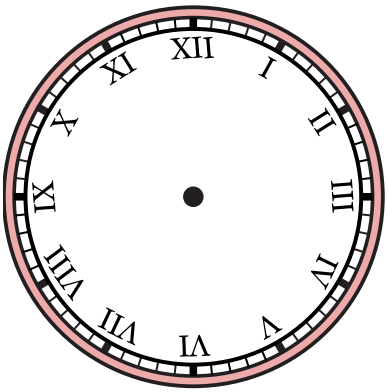

8) 7:36

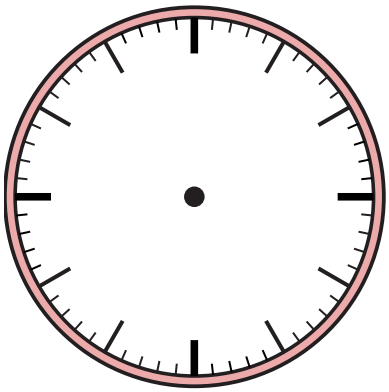

9) 5:32

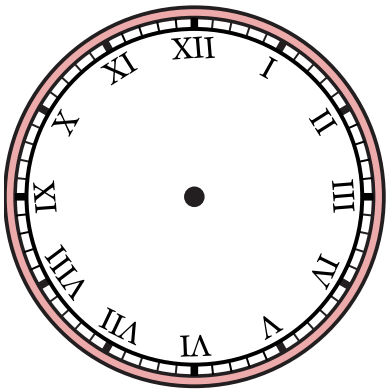

Creating Clocks Name: **Answer Key**

Draw the hour and minute hand on the clocks so they represent the time shown.

1) 9:45

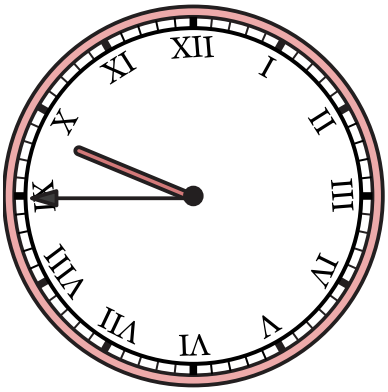

2) 5:55

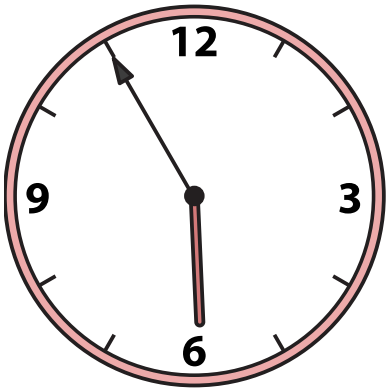

3) 9:06

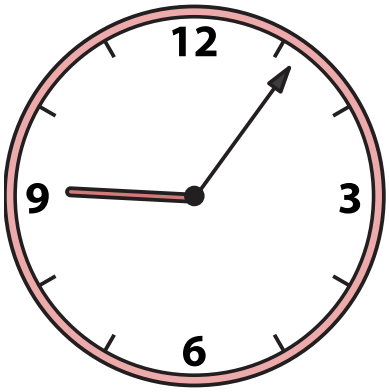

4)

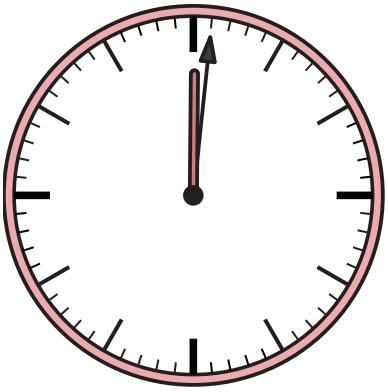

12:01

5) 7:17

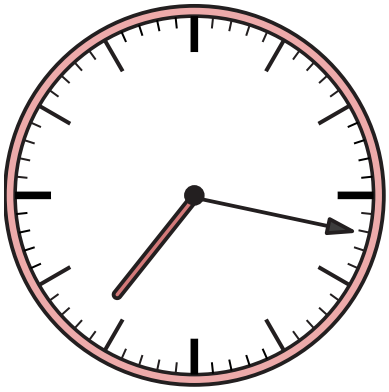

6) 2:10

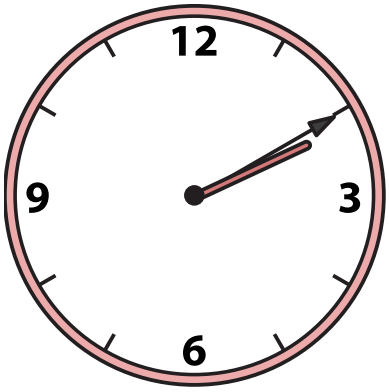

7) 7:02

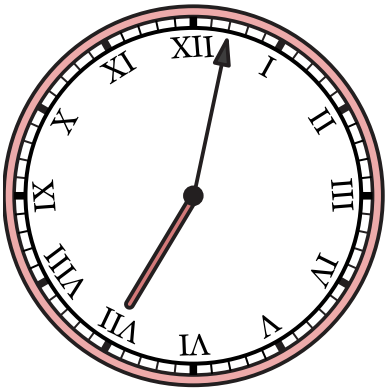

8) 7:36

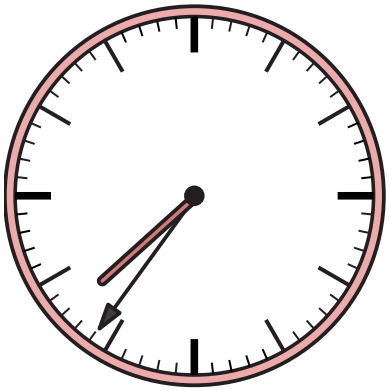

9) 5:32

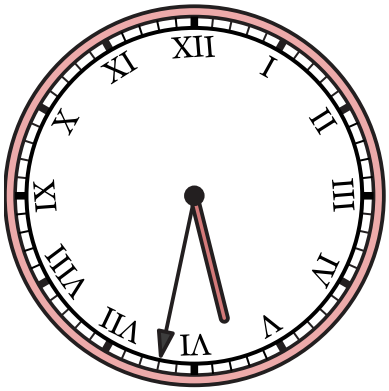