Multiplying Using Arrays (with factors of 10)

Name:

Use the array provided to solve each problem.

1)

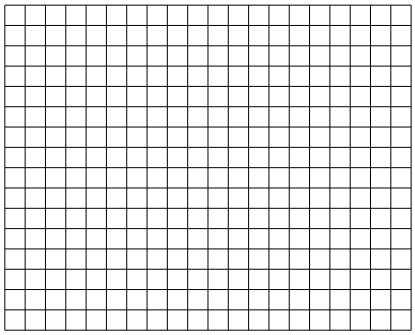

16×20 =

2)

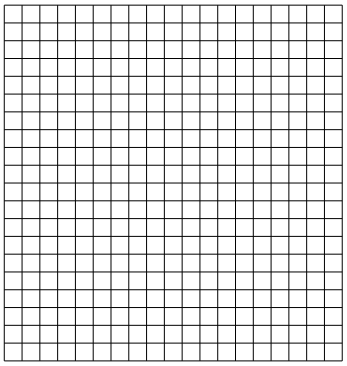

20×19 =

3)

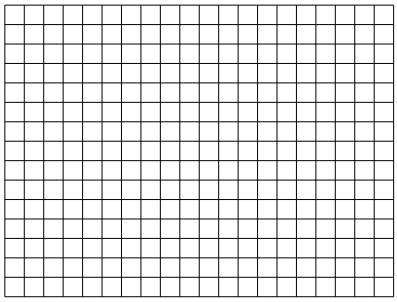

15×20 =

4)

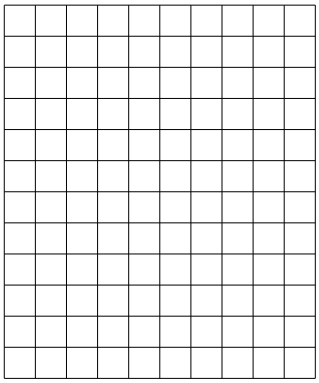

12×10 =

5)

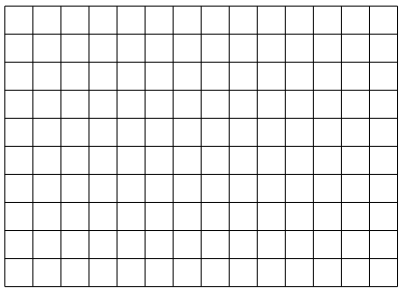

10×14 =

6)

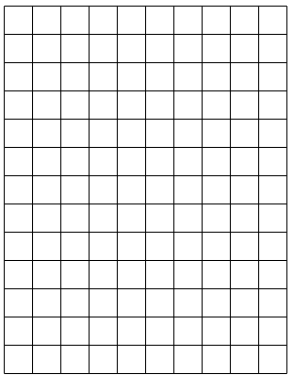

13×10 =

Answers

1. _____
2. _____
3. _____
4. _____
5. _____
6. _____

1-6	83	67	50	33	17	0

Multiplying Using Arrays (with factors of 10) Name: **Answer Key**

Use the array provided to solve each problem.

1)

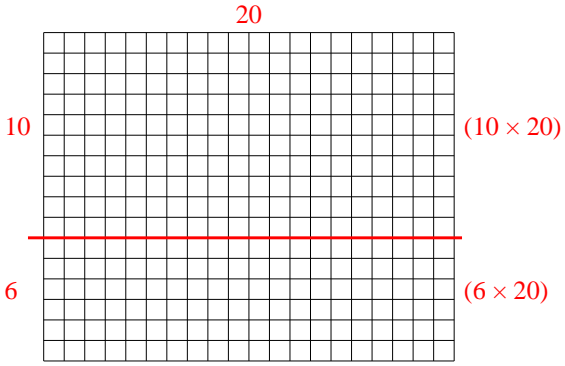

16×20 =

2)

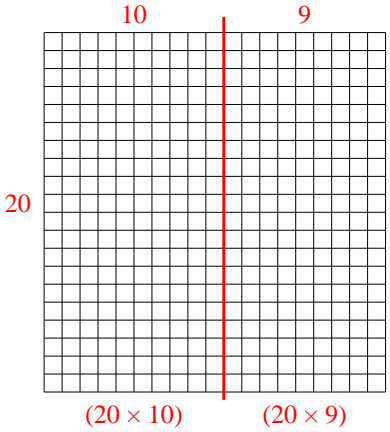

20×19 =

3)

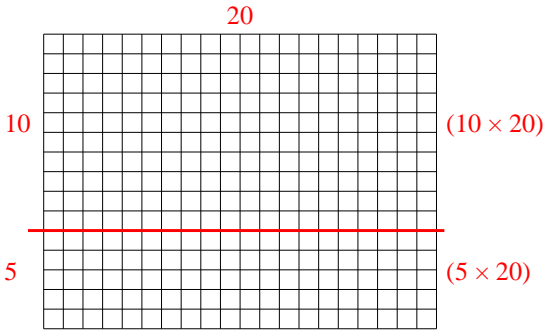

15×20 =

4)

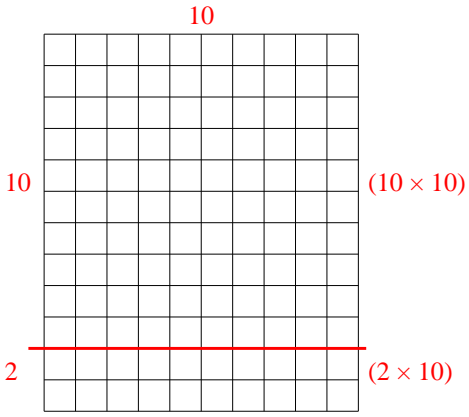

12×10 =

5)

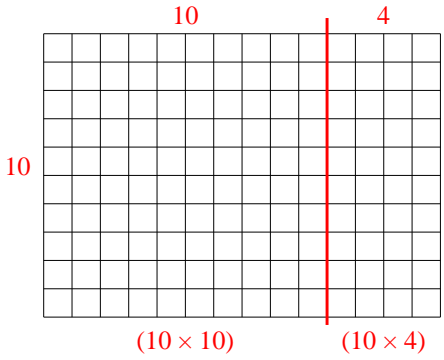

10×14 =

6)

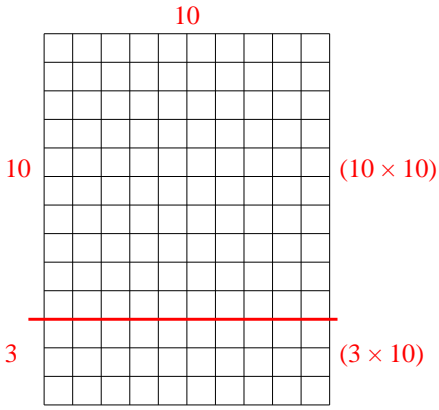

13×10 =

Answers

1. **320**
2. **380**
3. **300**
4. **120**
5. **140**
6. **130**

1-6	83	67	50	33	17	0